Visual Division

Name:

Use the shapes provided to answer the questions.

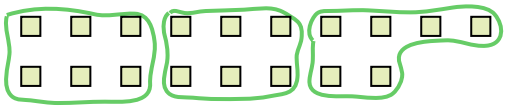

Ex) How many groups of 6 can you make with the 18 shapes below?

1)

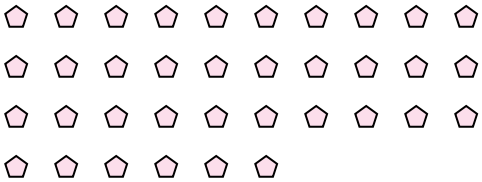

How many groups of 9 can you make with the 36 shapes below?

2)

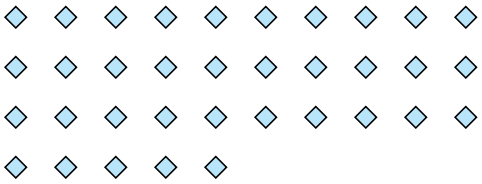

How many groups of 7 can you make with the 35 shapes below?

3)

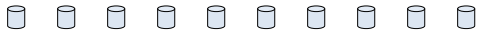

How many groups of 2 can you make with the 10 shapes below?

4)

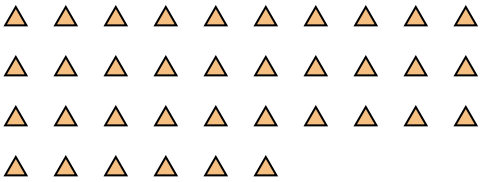

How many groups of 9 can you make with the 36 shapes below?

5)

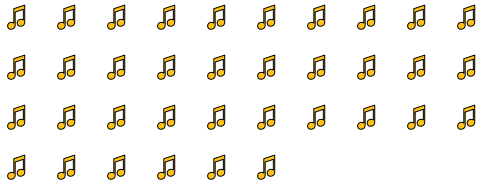

How many groups of 2 can you make with the 36 shapes below?

6)

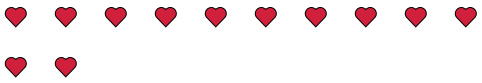

How many groups of 6 can you make with the 12 shapes below?

7)

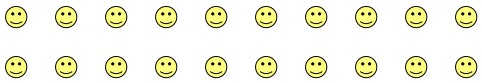

How many groups of 4 can you make with the 20 shapes below?

8)

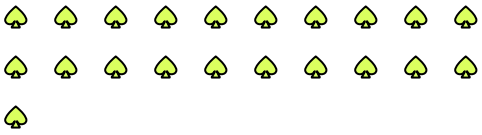

How many groups of 7 can you make with the 21 shapes below?

9)

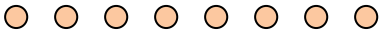

How many groups of 4 can you make with the 8 shapes below?

10)

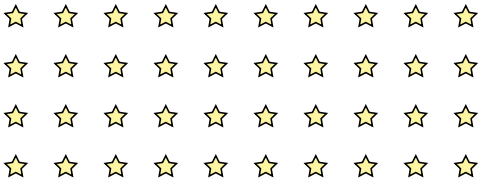

How many groups of 8 can you make with the 40 shapes below?

11)

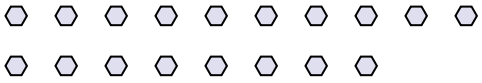

How many groups of 6 can you make with the 18 shapes below?

Answers

Ex. 3

1. _____
2. _____
3. _____
4. _____
5. _____
6. _____
7. _____
8. _____
9. _____
10. _____
11. _____

1-10	91	82	73	64	55	45	36	27	18	9
11	0									

Visual Division

Name: **Answer Key**

Use the shapes provided to answer the questions.

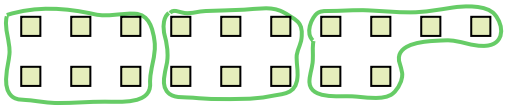

Ex) How many groups of 6 can you make with the 18 shapes below?

1)

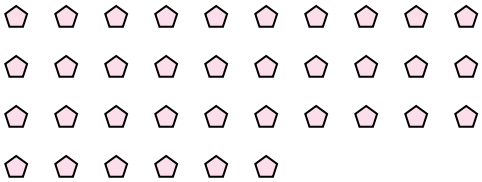

How many groups of 9 can you make with the 36 shapes below?

2)

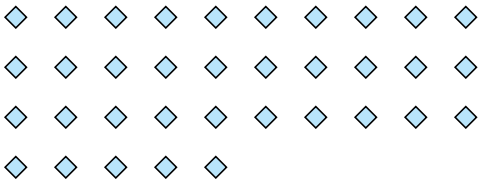

How many groups of 7 can you make with the 35 shapes below?

3)

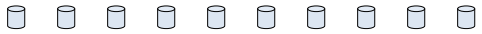

How many groups of 2 can you make with the 10 shapes below?

4)

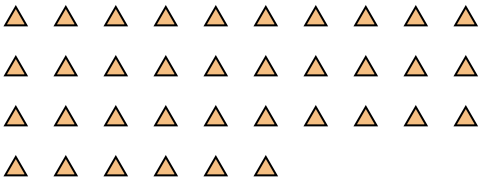

How many groups of 9 can you make with the 36 shapes below?

5)

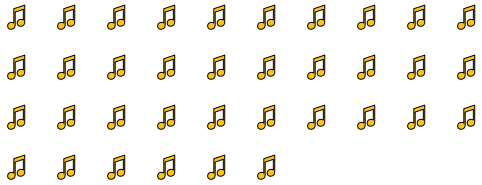

How many groups of 2 can you make with the 36 shapes below?

6)

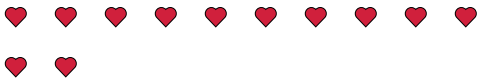

How many groups of 6 can you make with the 12 shapes below?

7)

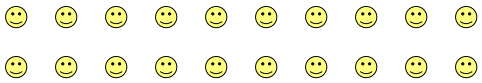

How many groups of 4 can you make with the 20 shapes below?

8)

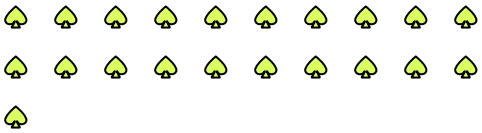

How many groups of 7 can you make with the 21 shapes below?

9)

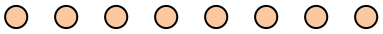

How many groups of 4 can you make with the 8 shapes below?

10)

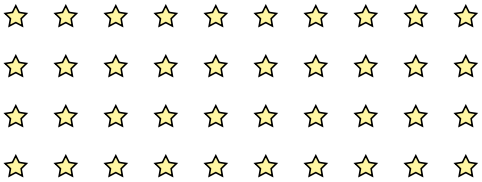

How many groups of 8 can you make with the 40 shapes below?

11)

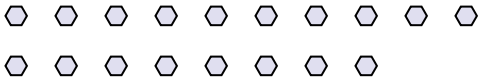

How many groups of 6 can you make with the 18 shapes below?

Answers

Ex.	3
1.	4
2.	5
3.	5
4.	4
5.	18
6.	2
7.	5
8.	3
9.	2
10.	5
11.	3

1-10	91	82	73	64	55	45	36	27	18	9
11	0									