Determining Fractions Visual

Name:

Determine which choice best answers each question.

1) Which of the shapes below is shaded to represent $^{2}/_{5}$?

A. 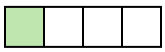
B. 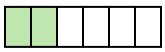
C. 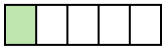
D. 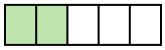

2) Which of the shapes below is shaded to represent $^{6}/_{10}$?

A. 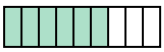
B. 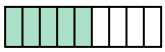
C. 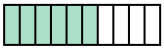
D. 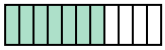

3) Which of the shapes below is shaded to represent $^{5}/_{10}$?

A. 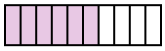
B. 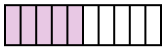
C. 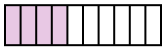
D. 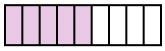

4) Which of the shapes below is shaded to represent $^{2}/_{4}$?

A. 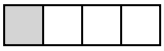
B. 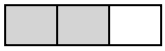
C. 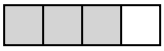
D. 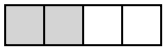

5) Which of the shapes below is shaded to represent $^{2}/_{6}$?

A. 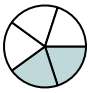
B. 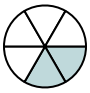
C. 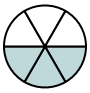
D. 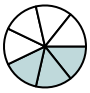

6) Which of the shapes below is shaded to represent $^{3}/_{8}$?

A. 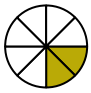
B. 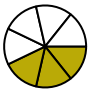
C. 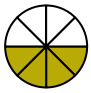
D. 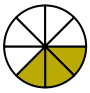

7) Which of the shapes below is shaded to represent $^{8}/_{10}$?

A. 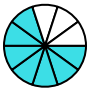
B. 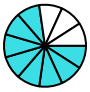
C. 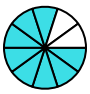
D. 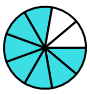

8) Which of the shapes below is shaded to represent $^{5}/_{8}$?

A. 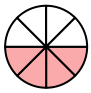
B. 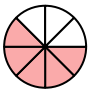
C. 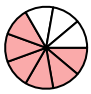
D. 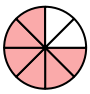

9)

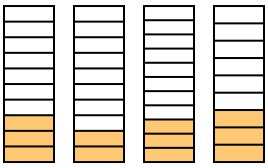

Which of the shapes below is shaded to represent $^{3}/_{10}$?

A. B. C. D.

10)

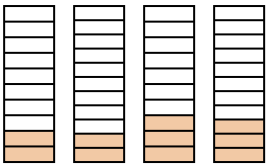

Which of the shapes below is shaded to represent $^{2}/_{10}$?

A. B. C. D.

Answers

1. _____
2. _____
3. _____
4. _____
5. _____
6. _____
7. _____
8. _____
9. _____
10. _____

Determining Fractions Visual

Name: **Answer Key**

Determine which choice best answers each question.

1) Which of the shapes below is shaded to represent $^{2}/_{5}$?

A. 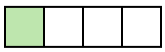
B. 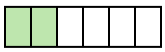
C. 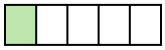
D. 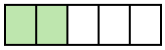

2) Which of the shapes below is shaded to represent $^{6}/_{10}$?

A. 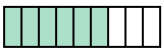
B. 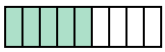
C. 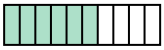
D. 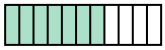

3) Which of the shapes below is shaded to represent $^{5}/_{10}$?

A. 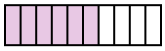
B. 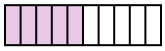
C. 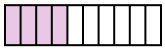
D. 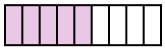

4) Which of the shapes below is shaded to represent $^{2}/_{4}$?

A. 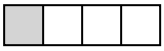
B. 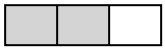
C. 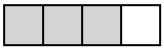
D. 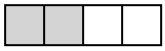

5) Which of the shapes below is shaded to represent $^{2}/_{6}$?

A. 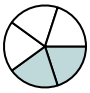
B. 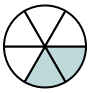
C. 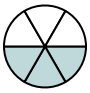
D. 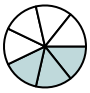

6) Which of the shapes below is shaded to represent $^{3}/_{8}$?

A. 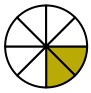
B. 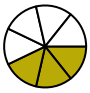
C. 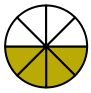
D. 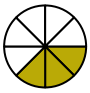

7) Which of the shapes below is shaded to represent $^{8}/_{10}$?

A. 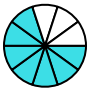
B. 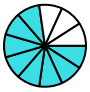
C. 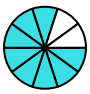
D. 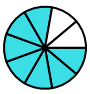

8) Which of the shapes below is shaded to represent $^{5}/_{8}$?

A. 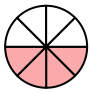
B. 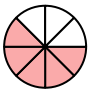
C. 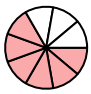
D. 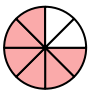

9)

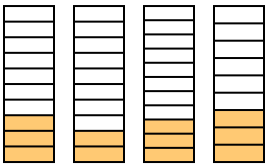

Which of the shapes below is shaded to represent $^{3}/_{10}$?

A. B. C. D.

10)

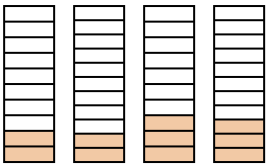

Which of the shapes below is shaded to represent $^{2}/_{10}$?

A. B. C. D.

Answers

1. D
2. C
3. B
4. D
5. B
6. D
7. C
8. B
9. A
10. A