Redistributing Fractions

Name:

Solve each problem.

1)

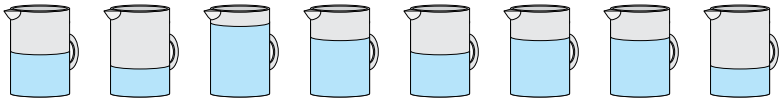

The pitchers below have different amounts of water in them.

$\frac{3}{6}$ $\frac{2}{6}$ $\frac{5}{6}$ $\frac{4}{6}$ $\frac{3}{6}$ $\frac{4}{6}$ $\frac{4}{6}$ $\frac{2}{6}$

If you were to redistribute the water so that each pitcher had the same amount, how much would be in each?

2)

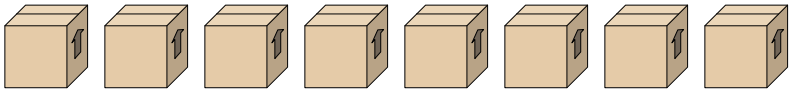

Look at the weight of the boxes below.

$\frac{1}{4}$ $\frac{2}{4}$ $\frac{1}{4}$ $\frac{1}{4}$ $\frac{2}{4}$ $\frac{3}{4}$ $\frac{2}{4}$ $\frac{3}{4}$

If you were to redistribute the material in the boxes so that each box had the same weight, how much would each weigh?

3)

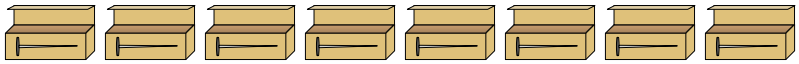

A builder had several boxes of nails that were partially full.

$\frac{5}{6}$ $\frac{3}{6}$ $\frac{1}{6}$ $\frac{4}{6}$ $\frac{4}{6}$ $\frac{3}{6}$ $\frac{2}{6}$ $\frac{5}{6}$

If he reorganized the nails so each box had the same quantity, how full would each box be?

4)

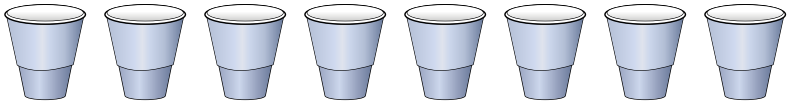

At a party, cups were filled with different amounts of soda.

$\frac{1}{7}$ $\frac{3}{7}$ $\frac{2}{7}$ $\frac{5}{7}$ $\frac{1}{7}$ $\frac{4}{7}$ $\frac{2}{7}$ $\frac{4}{7}$

If the soda had been poured into the cups evenly, how much would be in each cup?

5)

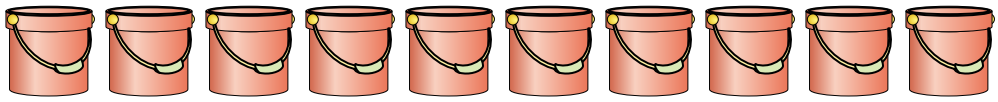

The buckets below are filled partially with sand.

$\frac{3}{6}$ $\frac{3}{6}$ $\frac{5}{6}$ $\frac{5}{6}$ $\frac{1}{6}$ $\frac{4}{6}$ $\frac{5}{6}$ $\frac{1}{6}$ $\frac{5}{6}$ $\frac{1}{6}$

If you wanted to make it so each bucket had the same amount, how much would each bucket be filled?

Answers

1. _____
2. _____
3. _____
4. _____
5. _____

Redistributing Fractions

Name: **Answer Key**

Solve each problem.

1)

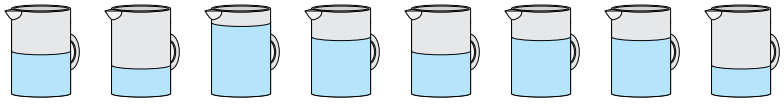

The pitchers below have different amounts of water in them.

$\frac{3}{6}$ $\frac{2}{6}$ $\frac{5}{6}$ $\frac{4}{6}$ $\frac{3}{6}$ $\frac{4}{6}$ $\frac{4}{6}$ $\frac{2}{6}$

If you were to redistribute the water so that each pitcher had the same amount, how much would be in each?

2)

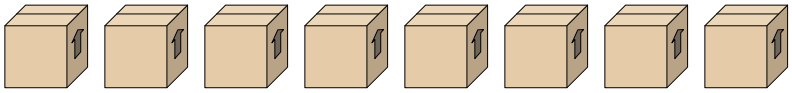

Look at the weight of the boxes below.

$\frac{1}{4}$ $\frac{2}{4}$ $\frac{1}{4}$ $\frac{1}{4}$ $\frac{2}{4}$ $\frac{3}{4}$ $\frac{2}{4}$ $\frac{3}{4}$

If you were to redistribute the material in the boxes so that each box had the same weight, how much would each weigh?

3)

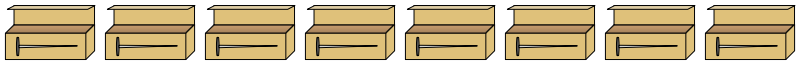

A builder had several boxes of nails that were partially full.

$\frac{5}{6}$ $\frac{3}{6}$ $\frac{1}{6}$ $\frac{4}{6}$ $\frac{4}{6}$ $\frac{3}{6}$ $\frac{2}{6}$ $\frac{5}{6}$

If he reorganized the nails so each box had the same quantity, how full would each box be?

4)

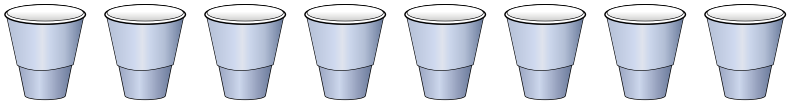

At a party, cups were filled with different amounts of soda.

$\frac{1}{7}$ $\frac{3}{7}$ $\frac{2}{7}$ $\frac{5}{7}$ $\frac{1}{7}$ $\frac{4}{7}$ $\frac{2}{7}$ $\frac{4}{7}$

If the soda had been poured into the cups evenly, how much would be in each cup?

5)

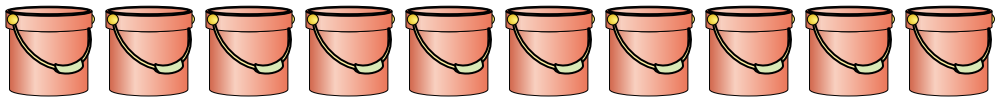

The buckets below are filled partially with sand.

$\frac{3}{6}$ $\frac{3}{6}$ $\frac{5}{6}$ $\frac{5}{6}$ $\frac{1}{6}$ $\frac{4}{6}$ $\frac{5}{6}$ $\frac{1}{6}$ $\frac{5}{6}$ $\frac{1}{6}$

If you wanted to make it so each bucket had the same amount, how much would each bucket be filled?

Answers

1. $\frac{27}{48} = \frac{9}{16}$
2. $\frac{15}{32}$
3. $\frac{27}{48} = \frac{9}{16}$
4. $\frac{22}{56} = \frac{11}{28}$
5. $\frac{33}{60} = \frac{11}{20}$