Naming Fractions

Name:

Determine which letter best describes the shaded portion.

1)

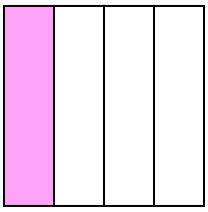

A. one-fourth
B. one-half
C. two-halves

2)

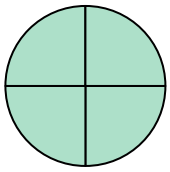

A. one-half
B. three-quarters
C. four-fourths

3)

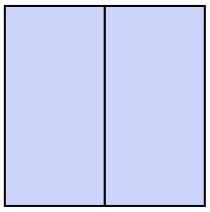

A. two-halves
B. three-quarters
C. one-fourth

4)

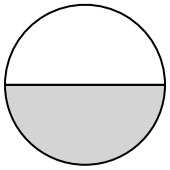

A. two-halves
B. four-fourths
C. one-half

5)

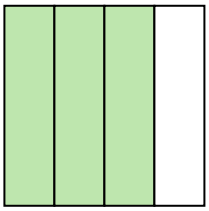

A. three-fourths
B. two-quarters
C. four-fourths

6)

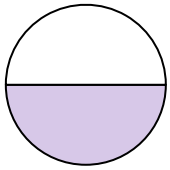

A. three-quarters
B. one-half
C. two-quarters

7)

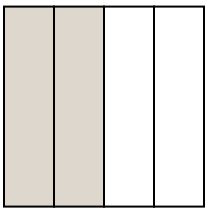

A. two-fourths
B. two-halves
C. three-quarters

8)

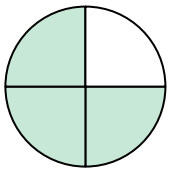

A. three-fourths
B. four-fourths
C. two-halves

9)

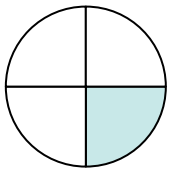

A. one-fourth
B. four-fourths
C. two-halves

Answers

1. _____
2. _____
3. _____
4. _____
5. _____
6. _____
7. _____
8. _____
9. _____

Naming Fractions

Name: **Answer Key**

Determine which letter best describes the shaded portion.

1)

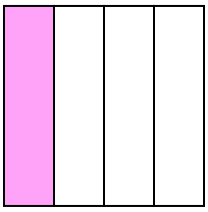

A. one-fourth
B. one-half
C. two-halves

2)

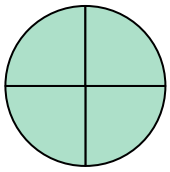

A. one-half
B. three-quarters
C. four-fourths

3)

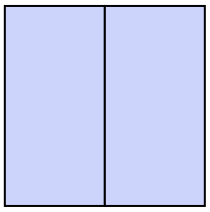

A. two-halves
B. three-quarters
C. one-fourth

4)

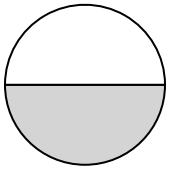

A. two-halves
B. four-fourths
C. one-half

5)

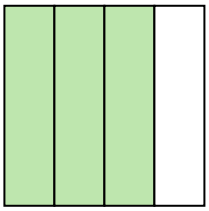

A. three-fourths
B. two-quarters
C. four-fourths

6)

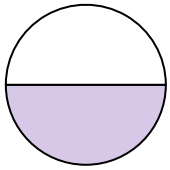

A. three-quarters
B. one-half
C. two-quarters

7)

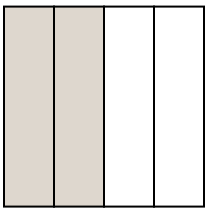

A. two-fourths
B. two-halves
C. three-quarters

8)

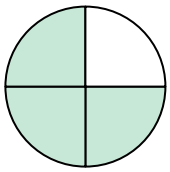

A. three-fourths
B. four-fourths
C. two-halves

9)

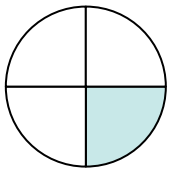

A. one-fourth
B. four-fourths
C. two-halves

Answers

1. A
2. C
3. A
4. C
5. A
6. B
7. A
8. A
9. A