Estimating Distance (American) Name:

Determine which letter best represents the length / height.

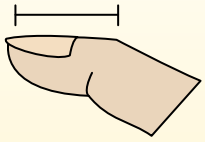

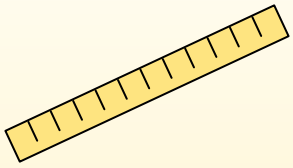

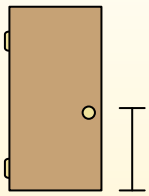

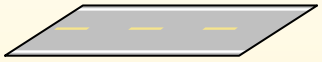

Inch (in)	Foot (ft)	Yard (yd)	Mile (mi)
An inch is about the distance of the last joint of your finger.	A foot is 12 inches. The length of a ruler.	1 yard is the same as 3 feet. From the floor to a door knob is about 1 yard.	A mile is 5,280 feet. Most major roads are at least a mile long.

1)

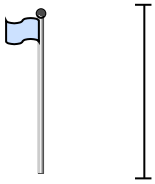

Flag Pole
A. 12 inches
B. 10 yards
C. 1 mile
D. 5 feet

2)

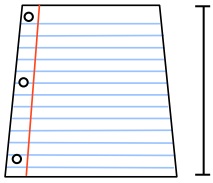

Notebook Paper
A. 11 inches
B. 1 yard
C. 2 feet
D. 6 inches

3)

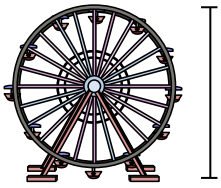

Ferris Wheel
A. 100 inches
B. 75 feet
C. 6 yards
D. 1 mile

4)

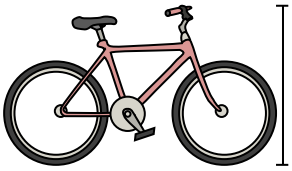

Bicycle
A. 3 yards
B. 3 inches
C. 1 yard
D. 10 inches

5)

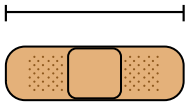

Bandage
A. 2 miles
B. 2 feet
C. 3 inches
D. 1 yard

6)

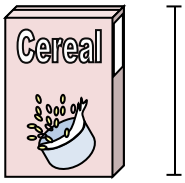

Cereal Box Height
A. 2 feet
B. 4 inches
C. 1 foot
D. 1 inch

7)

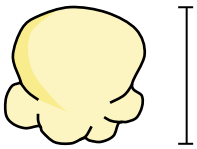

Popcorn
A. 1 inch
B. 7 inches
C. 1 mile
D. 3 feet

8)

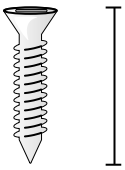

Screw
A. 8 inches
B. 1 yard
C. 10 inches
D. 1 inch

9)

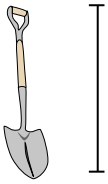

Shovel
A. 11 inches
B. 3 yards
C. 4 feet
D. 2 feet

Answers

1. _____
2. _____
3. _____
4. _____
5. _____
6. _____
7. _____
8. _____
9. _____

Estimating Distance (American) Name: **Answer Key**

Determine which letter best represents the length / height.

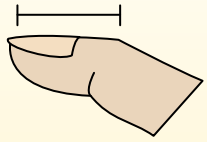

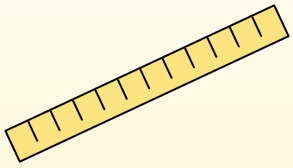

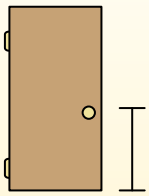

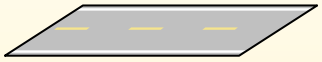

Inch (in)	Foot (ft)	Yard (yd)	Mile (mi)
An inch is about the distance of the last joint of your finger.	A foot is 12 inches. The length of a ruler.	1 yard is the same as 3 feet. From the floor to a door knob is about 1 yard.	A mile is 5,280 feet. Most major roads are at least a mile long.

1)

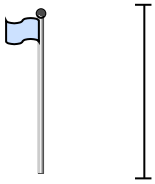

Flag Pole
A. 12 inches
B. 10 yards
C. 1 mile
D. 5 feet

2)

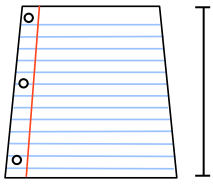

Notebook Paper
A. 11 inches
B. 1 yard
C. 2 feet
D. 6 inches

3)

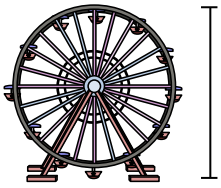

Ferris Wheel
A. 100 inches
B. 75 feet
C. 6 yards
D. 1 mile

4)

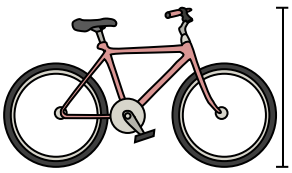

Bicycle
A. 3 yards
B. 3 inches
C. 1 yard
D. 10 inches

5)

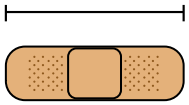

Bandage
A. 2 miles
B. 2 feet
C. 3 inches
D. 1 yard

6)

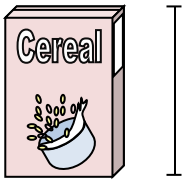

Cereal Box Height
A. 2 feet
B. 4 inches
C. 1 foot
D. 1 inch

7)

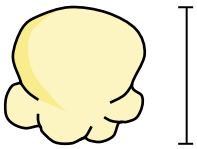

Popcorn
A. 1 inch
B. 7 inches
C. 1 mile
D. 3 feet

8)

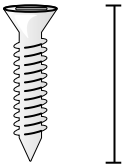

Screw
A. 8 inches
B. 1 yard
C. 10 inches
D. 1 inch

9)

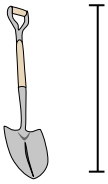

Shovel
A. 11 inches
B. 3 yards
C. 4 feet
D. 2 feet

Answers

1. B
2. A
3. B
4. C
5. C
6. C
7. A
8. D
9. C