Identifying Groups of 100

Name:

Use the groups to answer each question.

1)

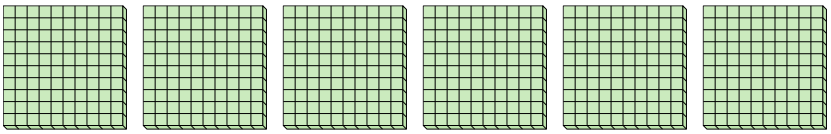

a. How many groups of 100 are there?
b.How many small blocks are there total?

2)

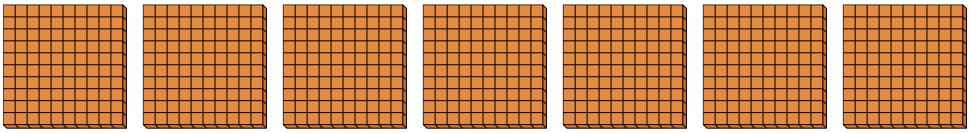

a. How many groups of 100 are there?
b.How many small blocks are there total?

3)

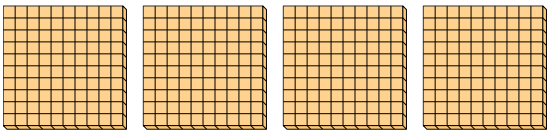

a. How many groups of 100 are there?
b.How many small blocks are there total?

4)

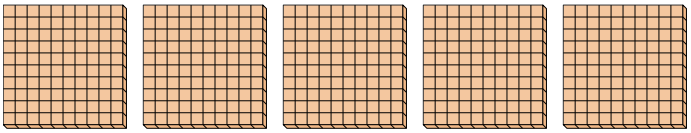

a. How many groups of 100 are there?
b.How many small blocks are there total?

5)

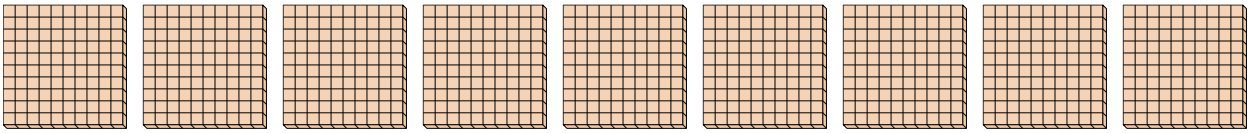

a. How many groups of 100 are there?
b.How many small blocks are there total?

6)

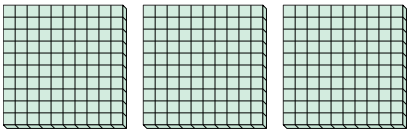

a. How many groups of 100 are there?
b.How many small blocks are there total?

7)

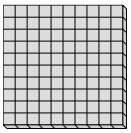

a. How many groups of 100 are there?
b.How many small blocks are there total?

Answers

1. ____ ____
2. ____ ____
3. ____ ____
4. ____ ____
5. ____ ____
6. ____ ____
7. ____ ____

1-7	86	71	57	43	29	14	0

Identifying Groups of 100

Name: **Answer Key**

Use the groups to answer each question.

1)

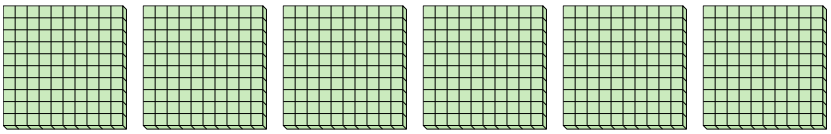

a. How many groups of 100 are there?
b.How many small blocks are there total?

2)

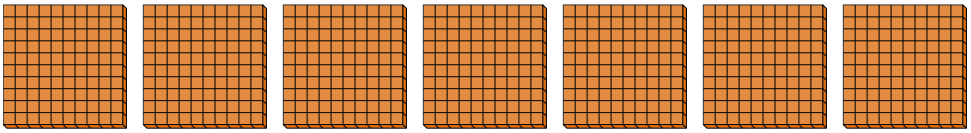

a. How many groups of 100 are there?
b.How many small blocks are there total?

3)

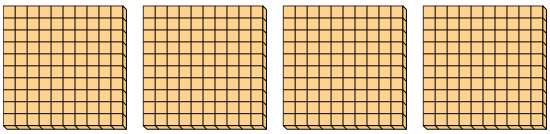

a. How many groups of 100 are there?
b.How many small blocks are there total?

4)

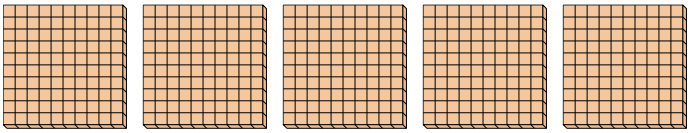

a. How many groups of 100 are there?
b.How many small blocks are there total?

5)

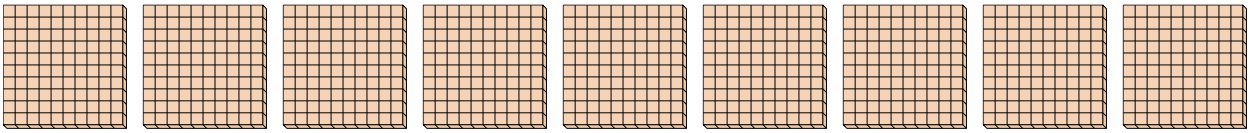

a. How many groups of 100 are there?
b.How many small blocks are there total?

6)

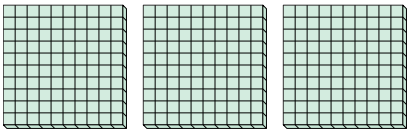

a. How many groups of 100 are there?
b.How many small blocks are there total?

7)

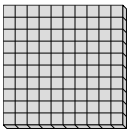

a. How many groups of 100 are there?
b.How many small blocks are there total?

Answers

1. 6 600
2. 7 700
3. 4 400
4. 5 500
5. 9 900
6. 3 300
7. 1 100