Adding a Ray and Calculating Angle

Name:

Solve each problem.

1)

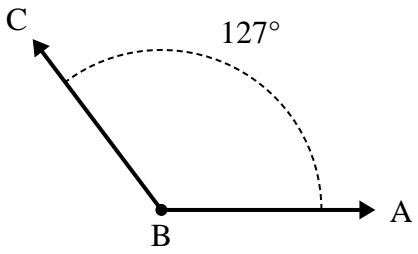

A. Draw and label ray BD so that it cuts angle ABC into two smaller angles, with angle ABD measuring 89 degrees.

B. What is the measure of angle DBC?

2)

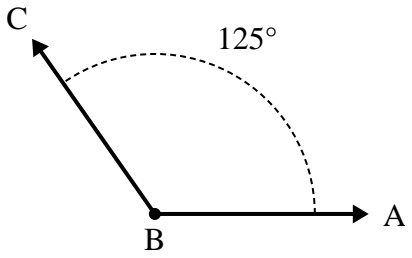

A. Draw and label ray BD so that it cuts angle ABC into two smaller angles, with angle DBC measuring 94 degrees.

B. What is the measure of angle ABD?

3)

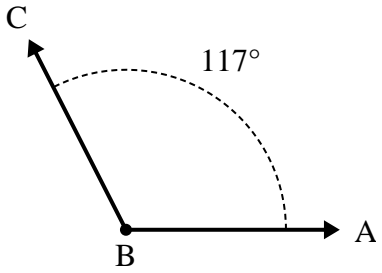

A. Draw and label ray BD so that it cuts angle ABC into two smaller angles, with angle DBC measuring 43 degrees.

B. What is the measure of angle ABD?

4)

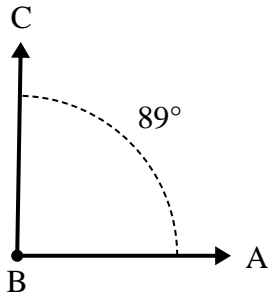

A. Draw and label ray BD so that it cuts angle ABC into two smaller angles, with angle ABD measuring 49 degrees.

B. What is the measure of angle DBC?

5)

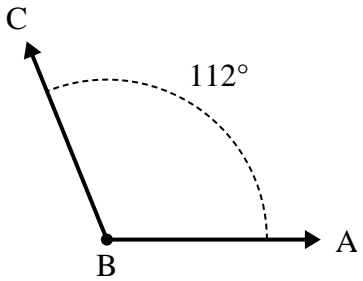

A. Draw and label ray BD so that it cuts angle ABC into two smaller angles, with angle DBC measuring 43 degrees.

B. What is the measure of angle ABD?

6)

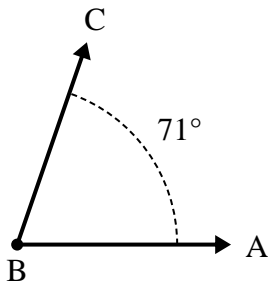

A. Draw and label ray BD so that it cuts angle ABC into two smaller angles, with angle DBC measuring 35 degrees.

B. What is the measure of angle ABD?

Answers

1. _____
2. _____
3. _____
4. _____
5. _____
6. _____

Adding a Ray and Calculating Angle

Name: **Answer Key**

Solve each problem.

1)

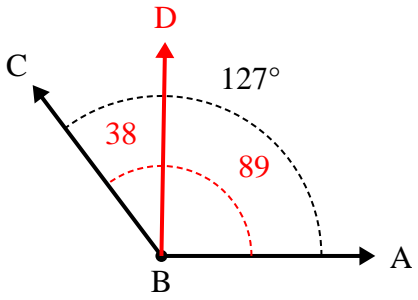

A. Draw and label ray BD so that it cuts angle ABC into two smaller angles, with angle ABD measuring 89 degrees.

B. What is the measure of angle DBC?

2)

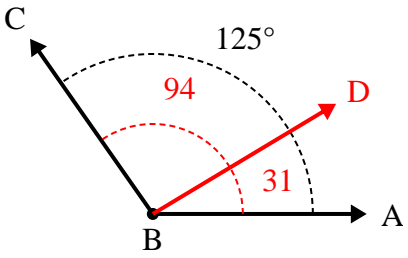

A. Draw and label ray BD so that it cuts angle ABC into two smaller angles, with angle DBC measuring 94 degrees.

B. What is the measure of angle ABD?

3)

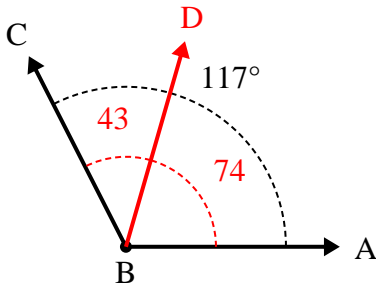

A. Draw and label ray BD so that it cuts angle ABC into two smaller angles, with angle DBC measuring 43 degrees.

B. What is the measure of angle ABD?

4)

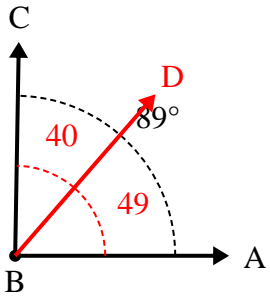

A. Draw and label ray BD so that it cuts angle ABC into two smaller angles, with angle ABD measuring 49 degrees.

B. What is the measure of angle DBC?

5)

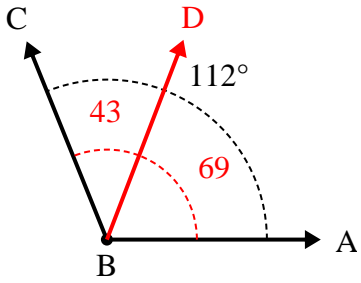

A. Draw and label ray BD so that it cuts angle ABC into two smaller angles, with angle DBC measuring 43 degrees.

B. What is the measure of angle ABD?

6)

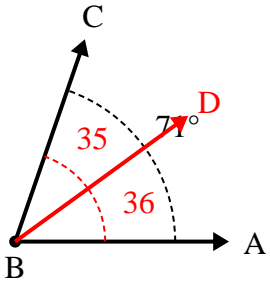

A. Draw and label ray BD so that it cuts angle ABC into two smaller angles, with angle DBC measuring 35 degrees.

B. What is the measure of angle ABD?

Answers

1. **38°**
2. **31°**
3. **74°**
4. **40°**
5. **69°**
6. **36°**

1-6	83	67	50	33	17	0